Tallong Public School Learning: Stage 1 Term 2 Week 4 18 May - 22 May 2020

	Monday	Tuesday	Wednesday	Thursday	Friday
Morning **English** We are asking that you complete at least 1 English activity each day and 1 Maths activity each day.	**Reading – PM eCollection** Go to your session in PM readers online and complete one of the session activities for your book **Spelling** Read your spelling words Write out your spelling words **Writing - Recount** Read with a family member for 15 mins. Draw what happened in the beginning of the story what happened in the middle and what happened at the end Write a 1-2 sentences for each of your pictures. **Reading Eggs** Log on and continue your lesson (20 mins)	**Reading – PM eCollection** Go to your session in PM readers online and complete one of the session activities for your book **Spelling** Read your spelling words Write out your spelling words Choose an activity from the Spelling Grid attached. **Writing:** What is your favourite room in your house? Why? You could draw or take a photo. Please give 3 reasons why it is your favourite room. **Reading Eggs** Log on and continue your lesson (20 mins)	**Reading – PM eCollection** Go to your session in PM readers online and complete one of the session activities for your book **Spelling** Read your spelling words Write out your spelling words Choose an activity from the Spelling Grid attached. **Writing**: Sentence work Adding interest to boring sentences. Using describing words adds interest to simple sentences. Worksheet - Boring Sentences **Reading Eggs** Log on and continue your lesson (20 mins).	**Lego Day** **Reading – PM eCollection** Go to your session in PM readers online and complete one of the session activities for your book **Spelling** Read your spelling words Write 6 sentences using 6 different spelling words. **Writing:** Today we are building something out of Lego (or similar) and writing about our model. Describe a special feature of your model and what you do with it. 'My model is a _____ and ___. It ____. I _____. Post a picture of your model and writing to share on Seesaw.	**ReadingPM eCollection** - go to your session in PM Readers Online and complete one of the session activities for your book **Spelling** Have someone test you on your spelling words. **Writing** - Gratitude Journal What did you learn this today/this week that you are grateful for? **Reading Eggs** Log on and continue your lesson (20 mins).

				Reading Eggs Log on and continue your lesson (20 mins).	
Break		Break	Break	Break	Break
Middle Mathematics	**Number** Count from 80 - 120 Skip count by 10s, 5s and 2s. Eg 10, 20, 30, ...110 5, 10, 15 ...100, 2, 4, 6, ...30 Worksheet - 10 More 10 Less Log onto Mathletics (20 mins)	**Data** The Pet Shop Worksheet - create a graph You could look in your fruit bowl and create your own picture graph about the number of different pieces of fruit in your bowl. Log onto Mathletics (20 mins)	**Number** Subtraction Worksheet - Using 20 counters or blocks complete the subtraction challenges Log onto Mathletics (20 mins)	**Patterns and Algebra** Skip count by 10s, 5s and 2s. Eg 10, 20, 30, ...110 5, 10, 15 ...100, 2, 4, 6, ...30 Worksheet - Skip counting mazes 10, 5, 2. Log onto Mathletics (20 mins)	**Number** Count from 90 to 140 Ask someone to call out numbers and you have to give them the number before and after Worksheet: Missing numbers Log onto Mathletics (20 mins)
Break		Break	Break	Break	Break
Afternoon	**History** Students draw a picture of themselves to show how they celebrate a birthday in their family. Ask: ● Do you go out to a restaurant to celebrate? ● Do you celebrate with grandparents,	**Science** Think about materials that are waterproof and are not waterproof. Watch the following video on materials that are and aren't waterproof. https://safeYouTube.net/w/gDSA Make an object for your	**Creative Arts** **Musical Statues -** Play a game of musical statues. Move around the room and when the music stops freeze as a statue. Then see which shapes you can make	**PE/PD/ Health** **Movement Skill: Jump** Practise jumping on the spot with your feet closely together. Try moving around a small space. Try a game of leap frog with some soft toys or cushions.	**Friday Fun!** This is your afternoon to enjoy something with your family (kind of like Developmental Play): get out the Lego, cook something together, play a board game or build something with blocks. Your choice!

	aunts and uncles? ● Do you have a cake? ● Do you get presents? ● Do you have a party? ● Do you go out somewhere special? ● Discuss special customs or traditions associated with a birthday.	garden, using waterproof items from around your house (make sure to get parents permission to use the items). Take a picture of your object and upload it to SeeSaw.	with your body when the music stops. eg. curl your body to make a circle. See if you can make a triangle or a square, maybe a different shape.	Sun Protection is important all year round. Watch this clip for tips on suncare. https://www.youtube.com/watch?v=7UWvqNeqX6E Tell a parent carer how you should keep safe from the sun.	

Year 1 Term 2 Week 4 Spelling Sheet

Focus: The digraph /sh/ making the sound 'sh' as in shark. Name:

Say the word, write the word	Monday	Tuesday	Wednesday	Thursday
Red Spelling Words				
shed				
shop				
ship				
fish				
she				
dish				
Orange Spelling Words				
fresh				
trash				
shark				
fresh				
crush				
splash				
Green Spelling Words				
splashing				
washing				

Year 2 Term 2 Week 4 Spelling Sheet

Focus: The digraph /oi/ making the sound 'oi' as in coin. Name:

Say the word, write the word	Monday	Tuesday	Wednesday	Thursday
Red Spelling Words				
oil				
coin				
boil				
soil				
join				
point				
Orange Spelling Words				
pointed				
moist				
joint				
spoil				
joined				
poison				
Green Spelling Words				
choice				
avoid				
avoiding				
voice				
android				
asteroid				
disappoint				
disappointment				

10 More 10 Less

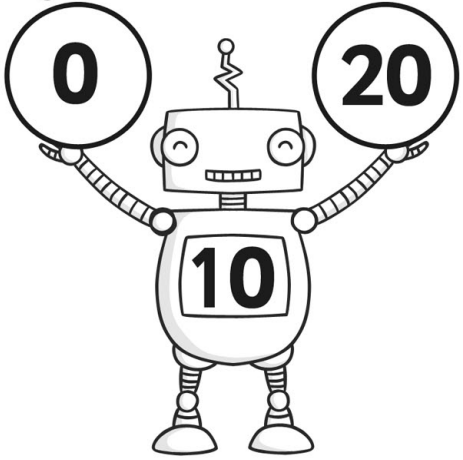

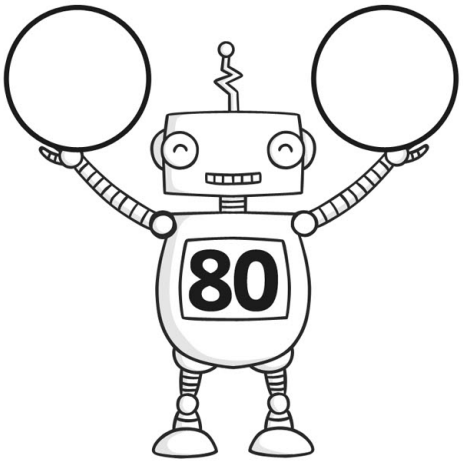

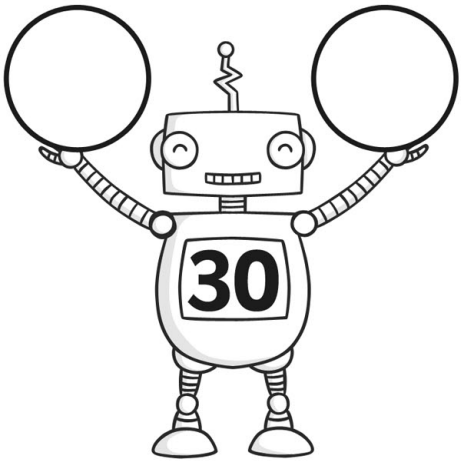

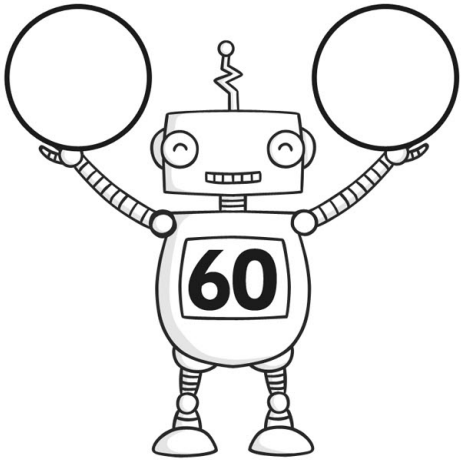

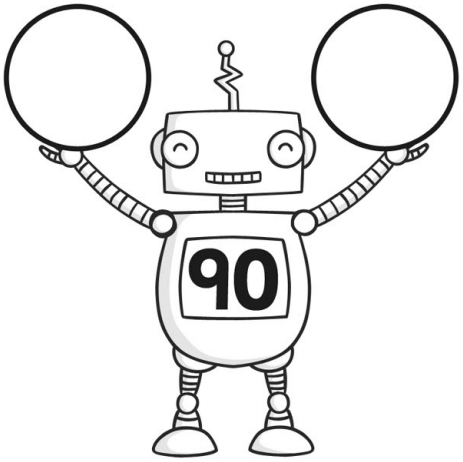

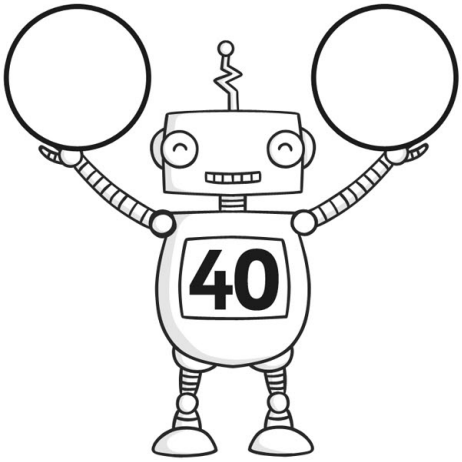

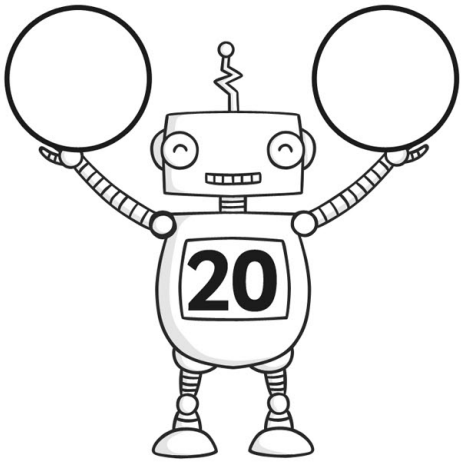

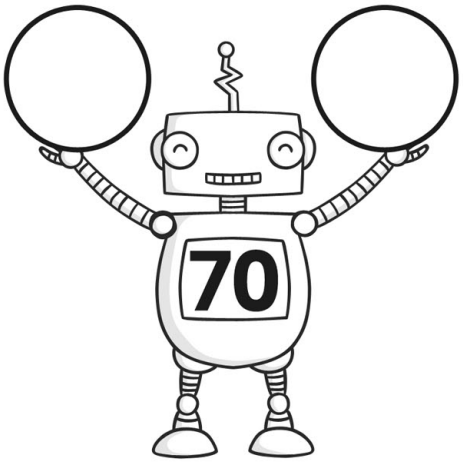

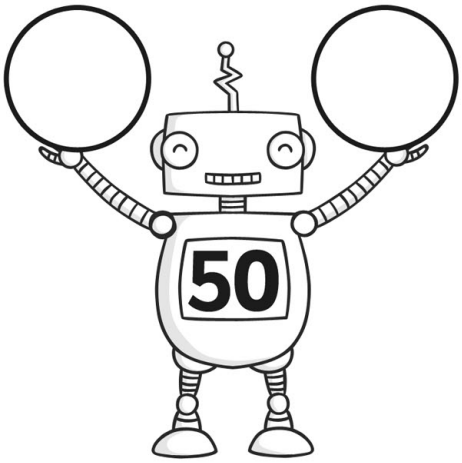

Can you find 10 more than and 10 less than the number in the robot's tummy?

E.g.

Word Work Activities

Silly Sentences

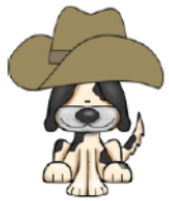

Write silly sentences with your words.

The cute dog has a big hat.

ABC Order

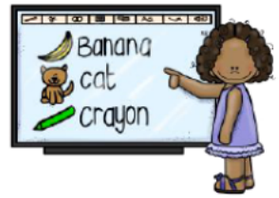

Write your words in alphabetical order.

Red/Blue Words

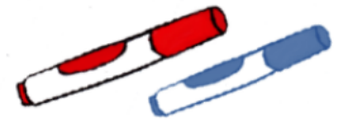

Write your words with red vowels (a e i o u) and blue consonants.

Rainbow Words

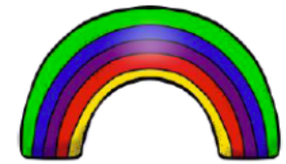

Write your words with different colours.

cat

Hidden Words Picture

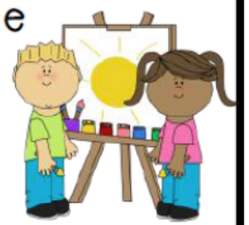

Draw a picture and hide your words inside.

Definition Detective

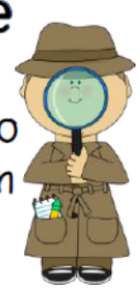

Choose 3 words. Use a dictionary to write the definition of each word.

Super Neat

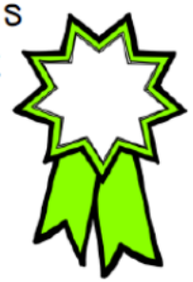

Write the words in your neatest printing.

Rhyming Words
Write each word, then make up rhyming words.

Sit

hit

bit

fit

Fancy Words
Write each word using fancy letters.

like

make WHERE

Syllable Sort
Break the words into syllables.

syl-la-ble

Magic Words
Write the words and make them disappear!

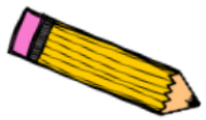

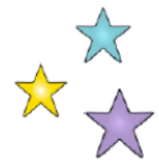

What

Wha _

Wh _ _

W _ _ _

Eye Spy

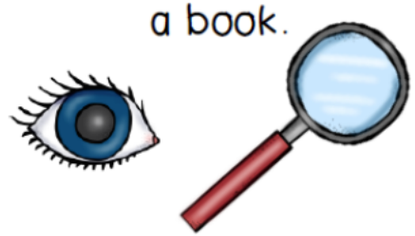

Find the words in a book.

© 2 SMART Chicks

Pets Bar Graph

Some children were asked about their favourite pet. Complete the bar graph using the information below and then answer the questions about the graph.

Pet	Tally
Dog	||||
Cat	~~||||~~
Bird	|||
Fish	|
Guinea Pig	||

5					
4					
3					
2					
1					
	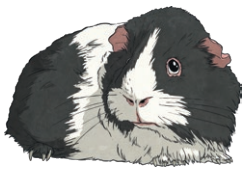	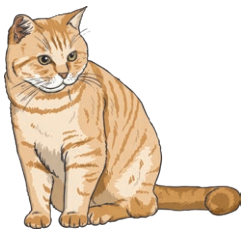	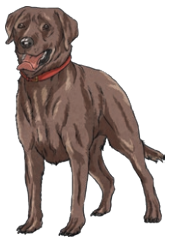	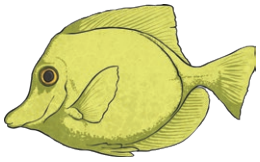	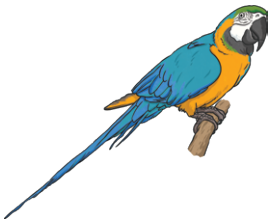

visit twinkl.com.au

Questions

1. Which animal is the most popular? Circle the picture of the animal which occurred the most.

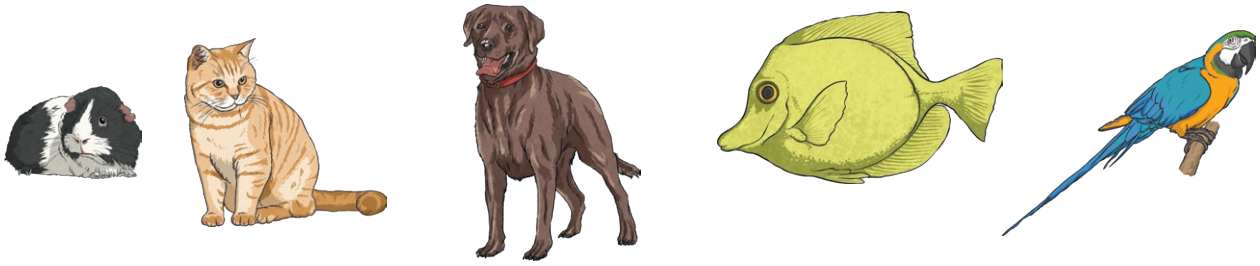

2. Which animal is the least popular? Circle the picture of the animal which occurred the least.

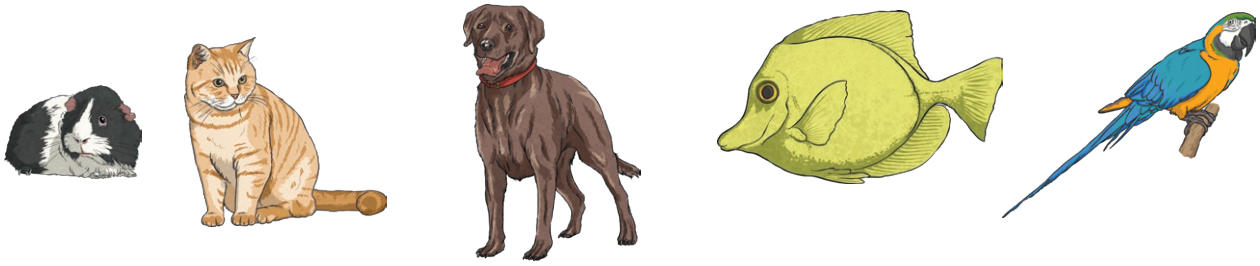

3. How many children took part in the survey? _____

4. How many children liked birds and cats? _____

5. How many children liked cats more than birds? _____

6. How many children liked dogs more than guinea pigs? _____

visit twinkl.com.au

10 More 10 Less

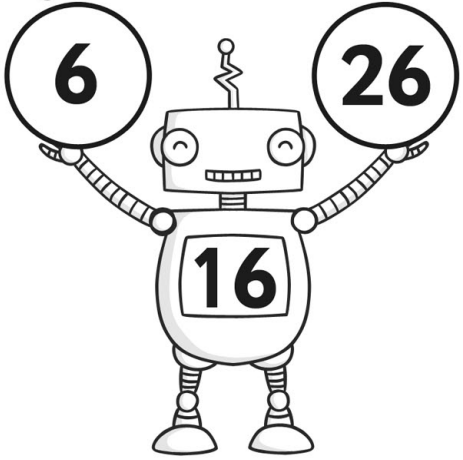

Can you find 10 more than and 10 less than the number in the robot's tummy?

E.g.

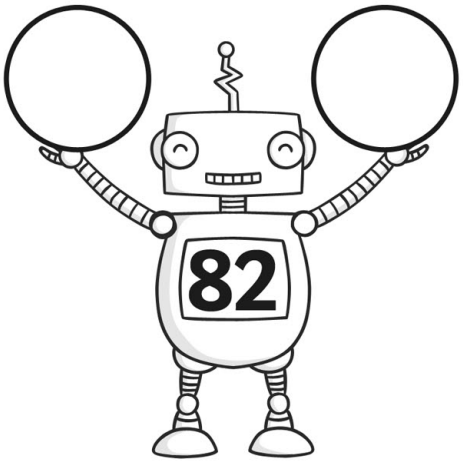

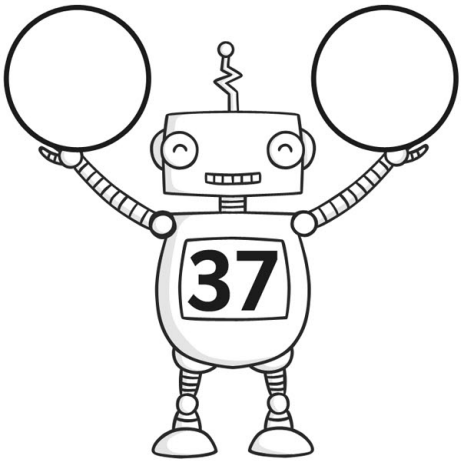

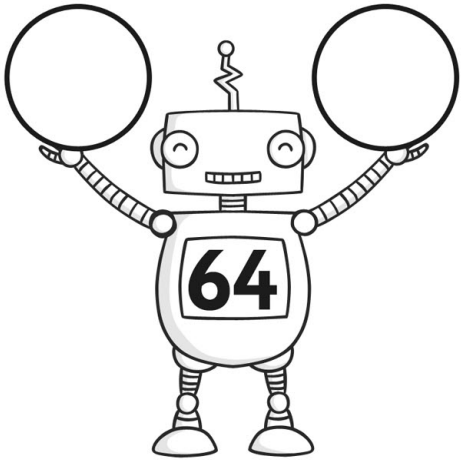

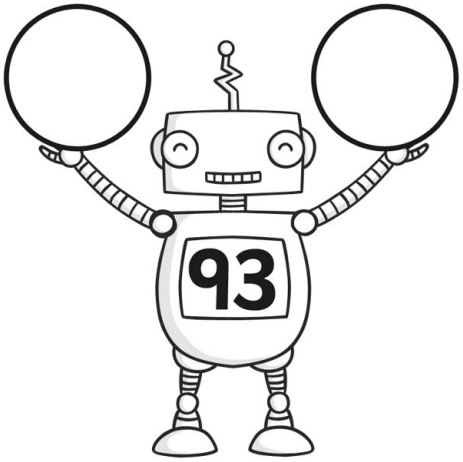

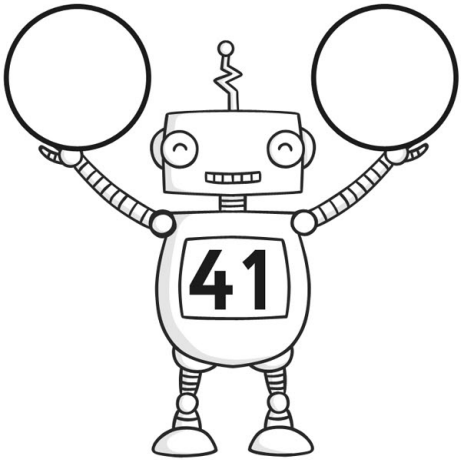

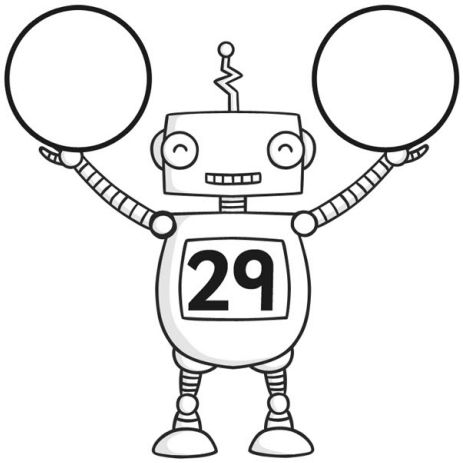

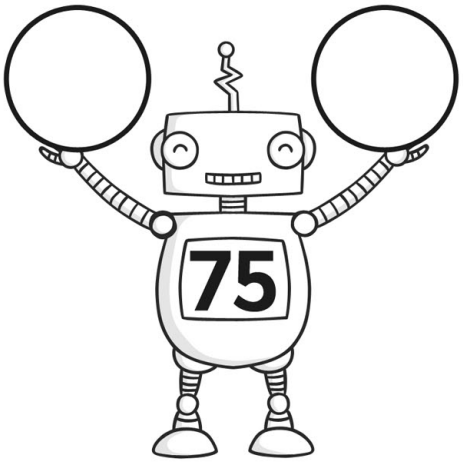

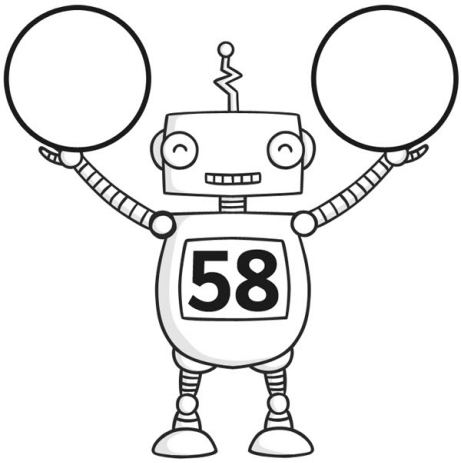

Boring Sentence

The dog slept on the bed.

Make it interesting

The _____ dog slept on the _____ bed.

Make it even better!

The _____ , _____ dog slept on the _____ , _____ bed.

TOPTEACHER
INSPIRED LEARNING.

Boring Sentence

The boy played with a ball.

Make it interesting

The _____ boy played with a _____ ball.

Make it even better!

The _____ , _____ boy played with a _____ , _____ ball.

TOPTEACHER
INSPIRED LEARNING.

Boring Sentence

The family swam at the beach.

Make it interesting

The _____ family swam at the _____ beach.

Make it even better!

The _____ , _____ family swam at the _____ , _____ beach.

TOPTEACHER
INSPIRED LEARNING.

Subtraction Number Bonds Challenges

Challenge 1

10 – 5 =	10 – 7 =	6 – 1 =
8 – 1 =	6 – 4 =	10 – 2 =
6 – 3 =	5 – 2 =	8 – 5 =
9 – 5 =	9 – 4 =	5 – 5 =
5 – 1 =	10 – 3 =	6 – 2 =
7 – 3 =	8 – 2 =	9 – 6 =
9 – 8 =	10 – 1 =	10 – 8 =
10 – 6 =	7 – 6 =	8 – 3 =
5 – 3 =	10 – 10 =	9 – 1 =
8 – 6 =	9 – 2 =	5 – 0 =
6 – 3 =	7 – 1 =	10 – 4 =
10 – 0 =	5 – 4 =	7 – 2 =
7 – 4 =	8 – 4 =	
10 – 9 =	9 – 3 =	

Let's Skip by 2's...

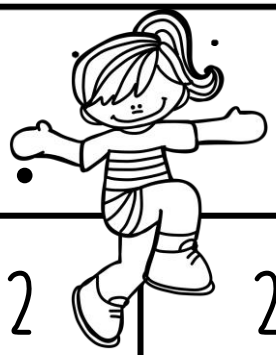

Start 2	4	10	12	22	24	28
10	6	8	10	26	42	44
12	16	20	12	38	40	46
20	18	16	14	36	44	48
22	20	30	32	34	46	50
24	26	28	42	44	48	Finish 52

Top Teacher RESOURCES

Let's Skip by 5's...

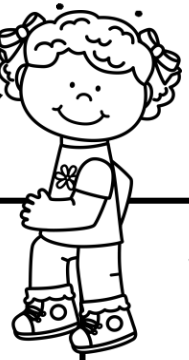

Start 5	15	35	40	35	40	45
10	30	30	45	55	60	50
15	20	25	50	65	70	55
5	10	15	55	75	80	60
10	70	65	60	70	85	65
15	75	80	85	90	95	Finish 100

Top Teacher RESOURCES

Let's Skip by 10's...

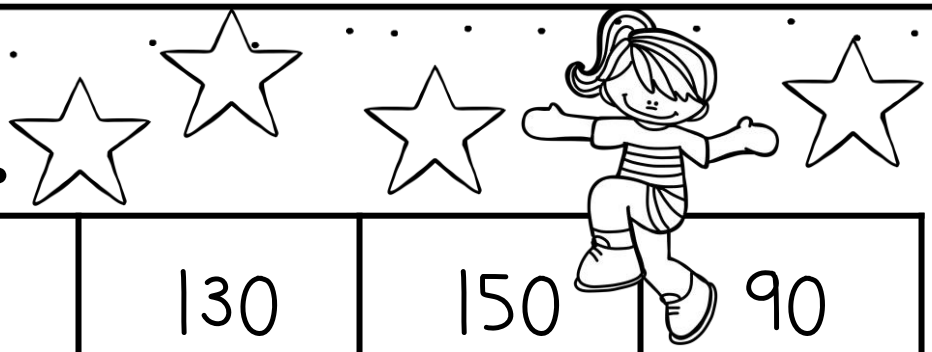

Start 10	20	30	100	130	150	90
30	90	40	160	60	230	240
40	80	50	60	70	220	250
30	50	100	90	80	210	260
130	120	110	180	190	200	270
140	150	160	170	200	290	Finish 280

Top Teacher RESOURCES

What did you learn today that you're grateful for?

Missing Numbers

Fill in the missing numbers from these sections of hundred squares.

14	15		17
	25	26	

83		85	86
93			96

36	37	
		48
56	57	58

		10
18	19	20
28	29	

Fill in the missing numbers in these number lines.

0 1 2 3 ☐ 5 6 7 ☐ 9 10 11 12 ☐ 14 15

16 18 20 ☐ 24 26 ☐ 30 32 ☐ 36

10 15 20 ☐ 30 35 40 ☐ ☐ 55 60 65 70 75 80

85 86 87 ☐ 89 90 ☐ 92 93 94 95 96 ☐ 98 99 100

40 41 42 ☐ 44 45 46 47 48 49 ☐ 51 ☐ 53 54 55 56 57 58 59 60